Animals and their foods

Grade 2 Science Worksheet

For each animal, write what it eats. Then write an:
“H” if it’s a herbivore, a
“C” if it’s a carnivore, or an
“O” if it’s an omnivore.

Herbivore *- an animal that just eats plants.*
Carnivore *- an animal that eats mostly meats.*
Omnivore *- an animal that eats both plants and meats.*

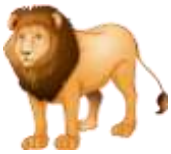		
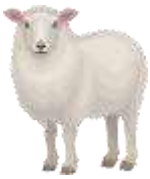		
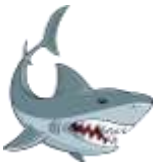		
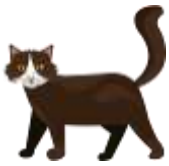		
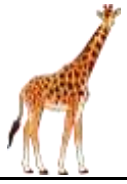		
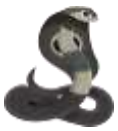		

Answers

Answers may vary.

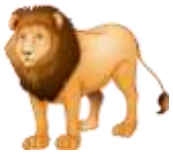	rabbits, rodents	C
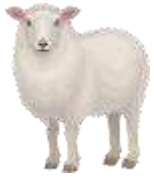	grass	H
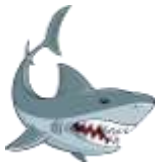	fish	C
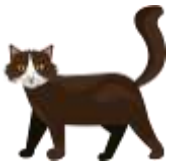	fish, vegetables	O
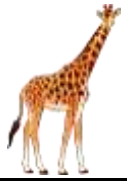	grass, leaves	H
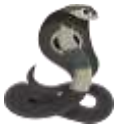	rats,chicken	C

Animals and their foods

Grade 2 Science Worksheet

For each animal, write what it eats. Then write an "H" if it's a herbivore, a "C" if it's a carnivore or an "O" if it's an omnivore.

Herbivore *- an animal that just eats plants.*
Carnivore *- an animal that eats mostly meats.*
Omnivore *- an animal that eats both plants and meats.*

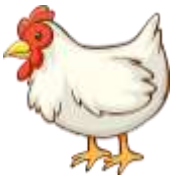		
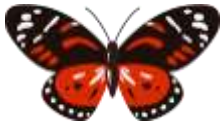		
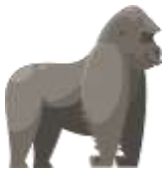		
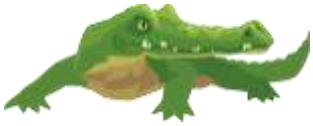		
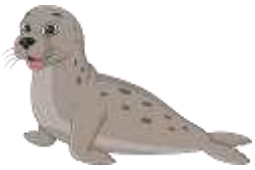		
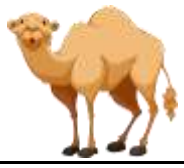		

Answers

Answers may vary.

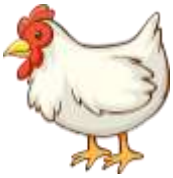	corn, seeds, lizards, worms	O
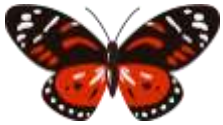	plants, flowers	H
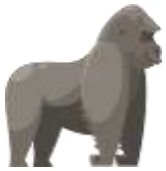	fruits, nuts, fish, insects	O
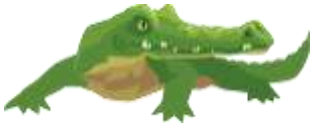	fish, birds	C
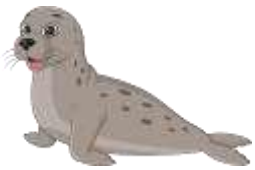	fish, squid	C
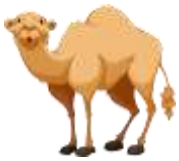	grass, grains, wheat	H

Food chains on land

Grade 2 Science Worksheet

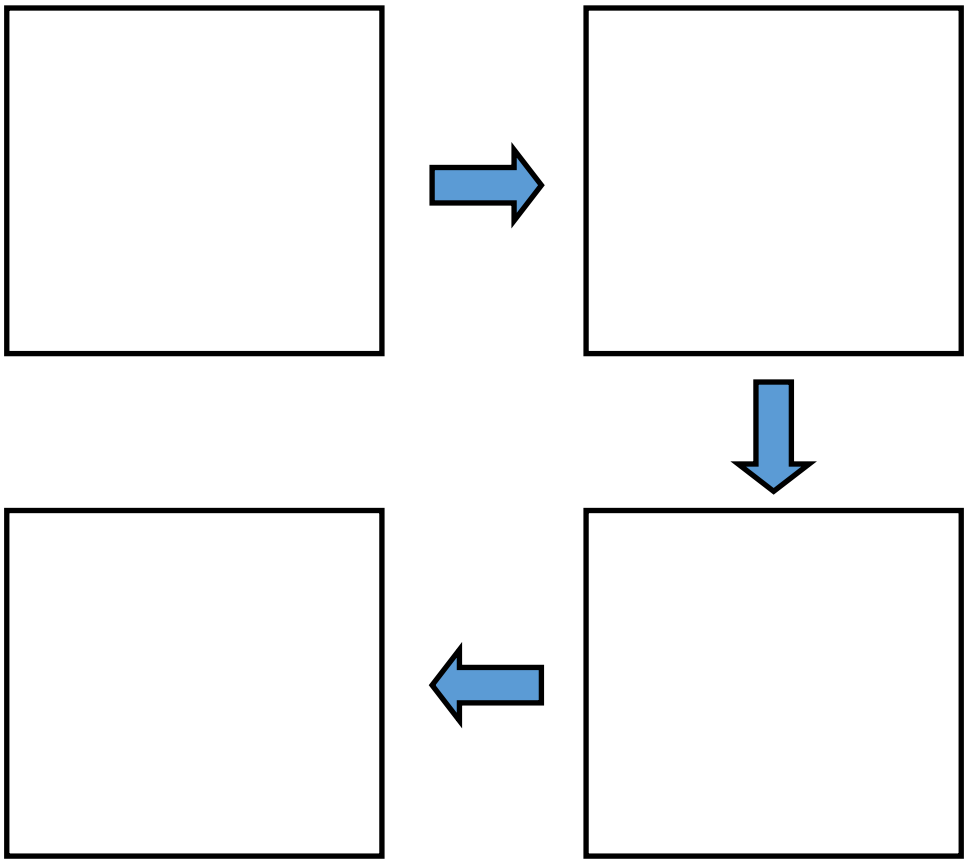

Cut and paste the pictures to show the flow of energy in the food chain.

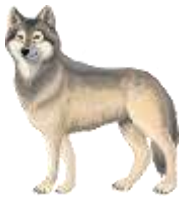	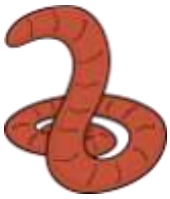	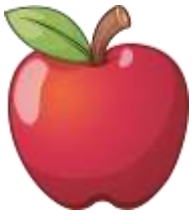	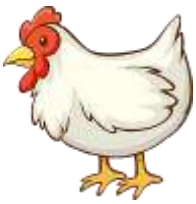
Wolf	Worm	Apple	Chicken

Is the worm a predator or prey? _____

Answers

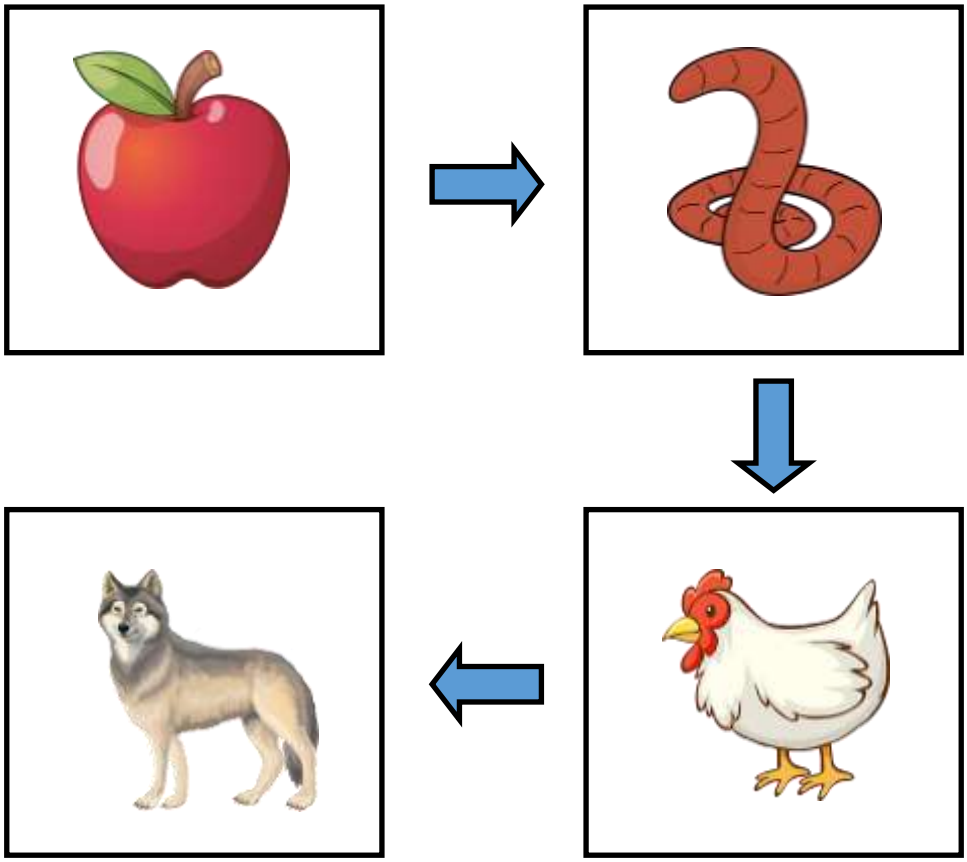

Is the worm a predator or prey? The worm is a prey.

Food chains in the water

Grade 2 Science Worksheet

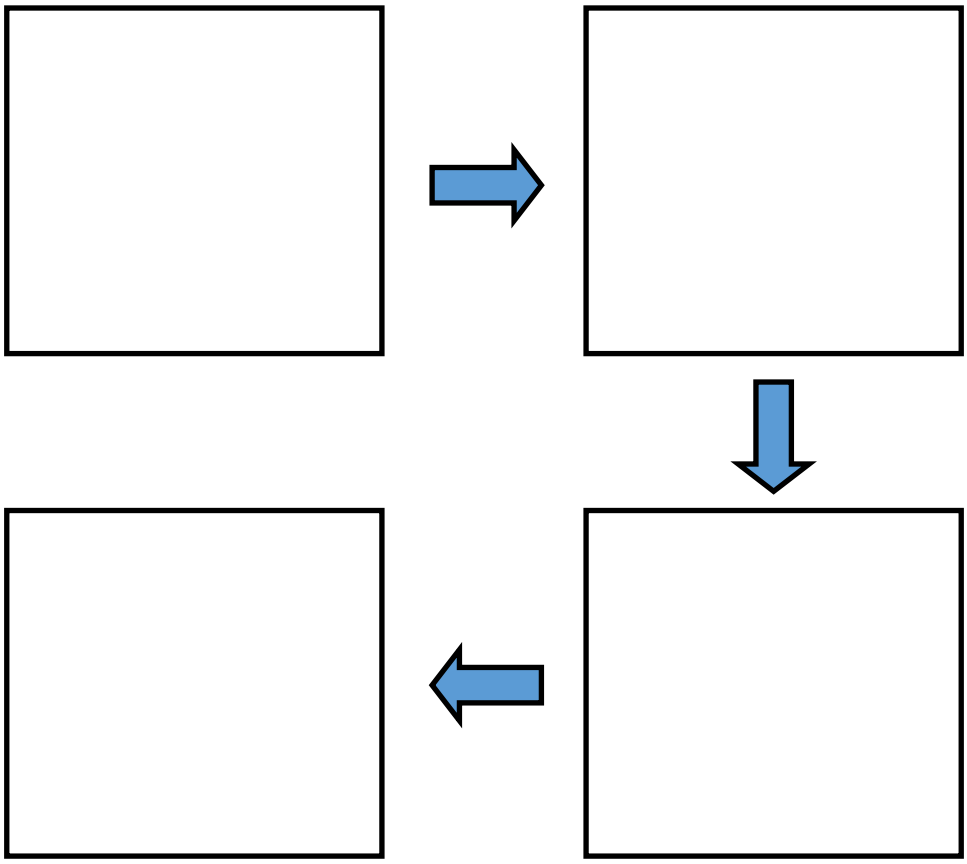

Cut and paste the pictures to show the flow of energy in the food chain.

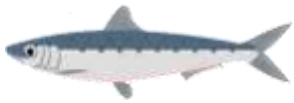	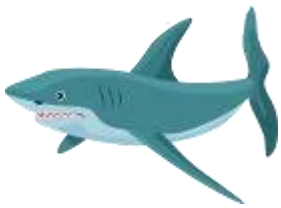	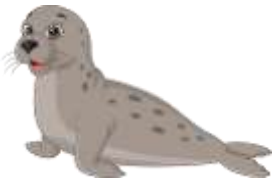	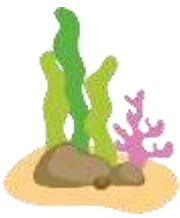
Fish	Shark	Seal	Algae

Is the shark a predator or prey? _____

Answers

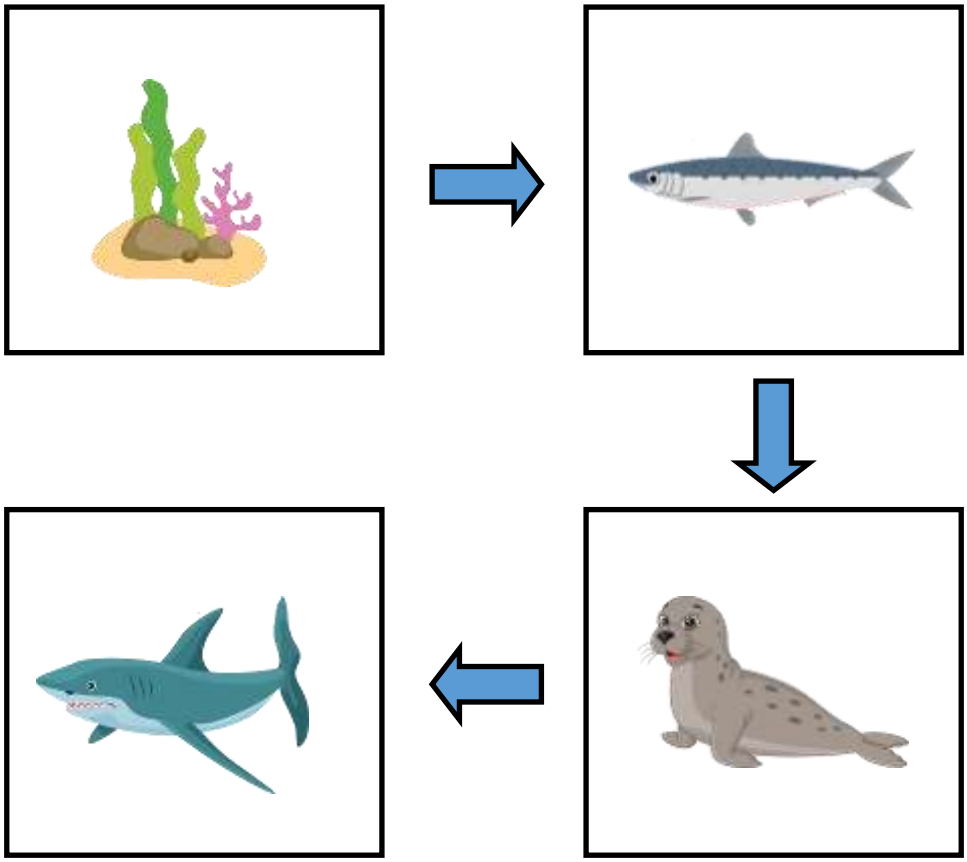

Is the shark a predator or prey? The shark is a predator.